Name: _____

1)

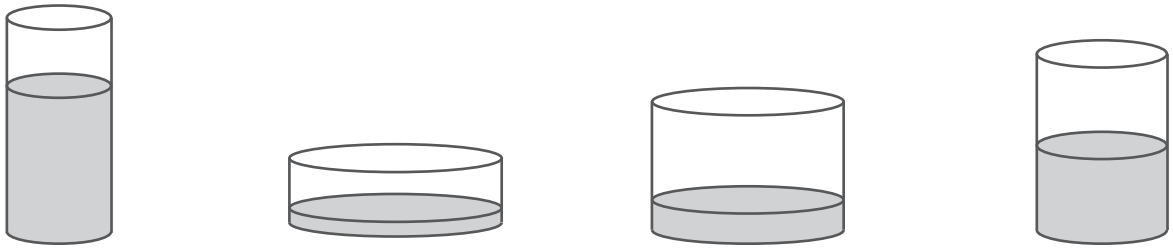

Which container is half-filled with water?

2)

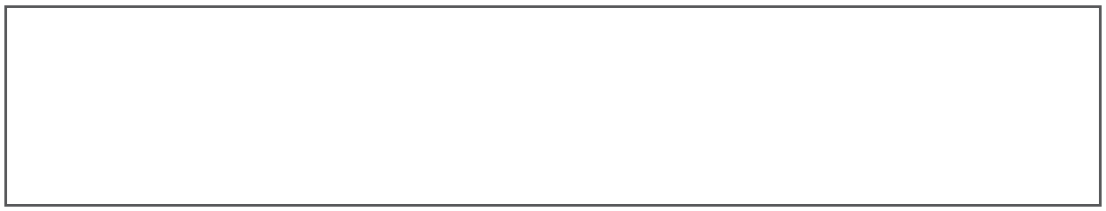

Color one half of this shape.

3)

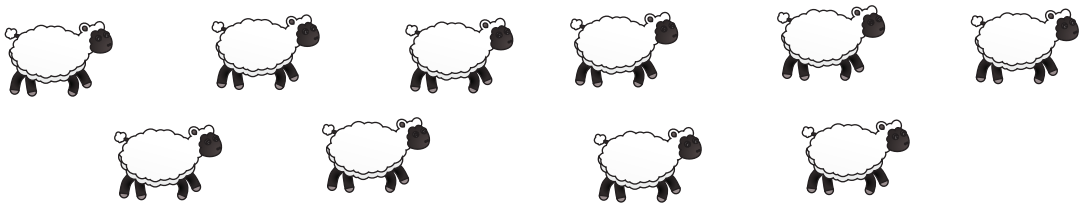

There are ten sheep. Circle half the sheep.

4)

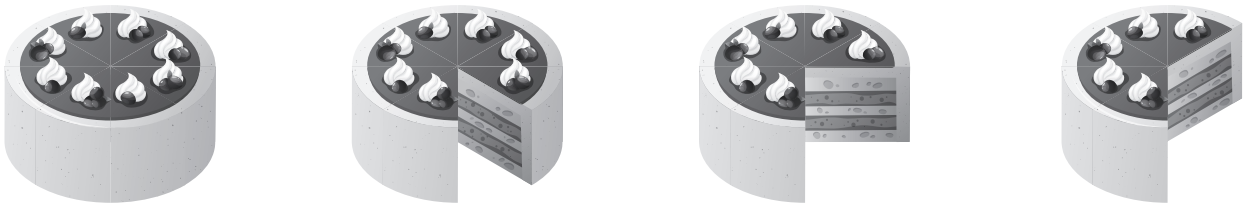

Which cake has one-quarter missing?

5)

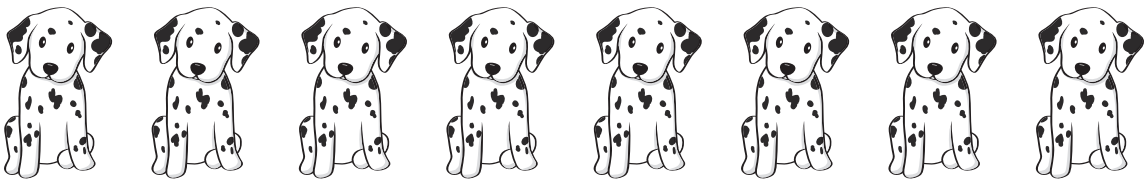

There are eight puppies. One-quarter of the puppies are female. How many female puppies are there? _____

COPYRIGHT STUDYLADDER

Name: _____

6)

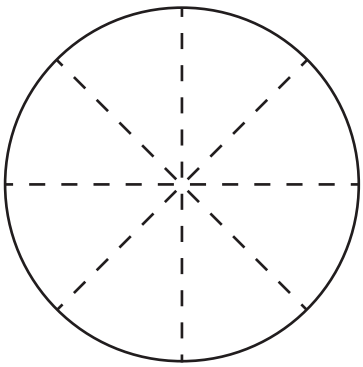

Color one-eighth of this shape.

7)

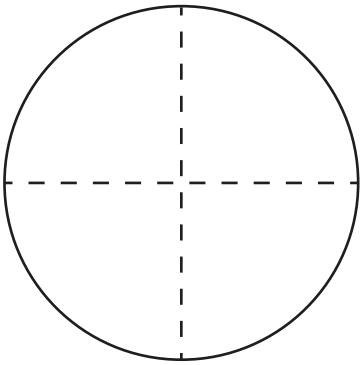

Color three-quarters of this shape.

8)

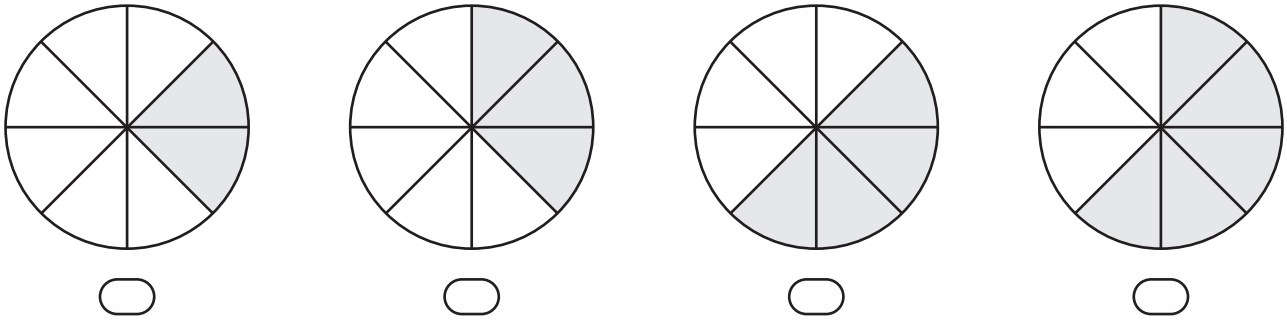

Which shape has three-eighths shaded gray

9)

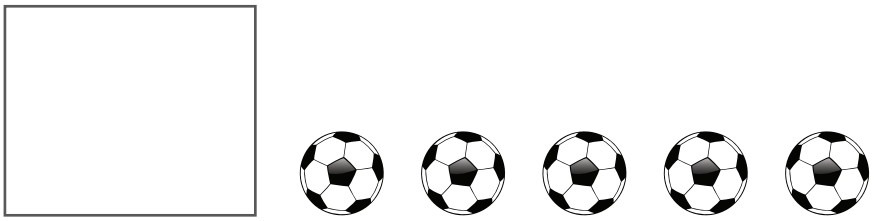

Half the balls are outside the box. How many balls are there altogether?

_____

10)

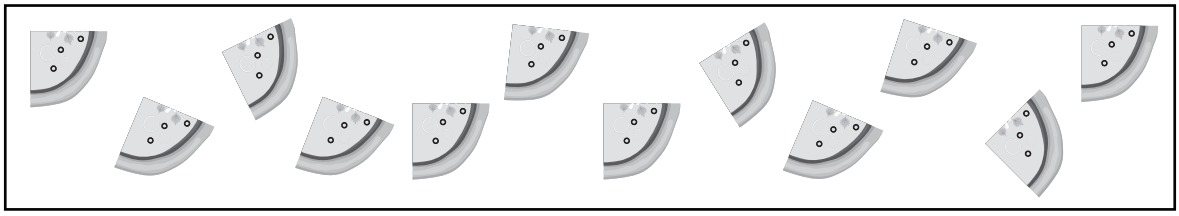

Sam cut some pizzas into quarters.
He put all the quarters on a tray.

How many whole pizzas did Sam cut? _____


COPYRIGHT STUDYLADDER