Name: _____

1)

a) 12 add 7 equals _____

b) 10 add _____ equals 17

c) 15 take away 6 equals _____

d) 17 take away _____ equals 11

2) Fill in the missing numbers.

a) 57 = [ ] + [7]

b) 245 = [200] + [ ] + [5]

c) 621 = [ ] + [20] + [1]

3) Complete the number bonds.

a)

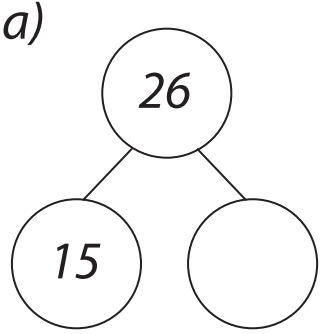

b)

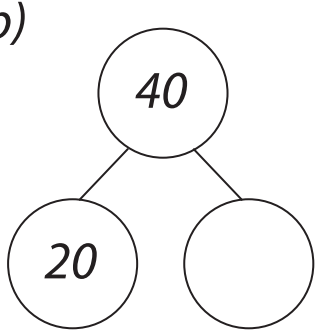

c)

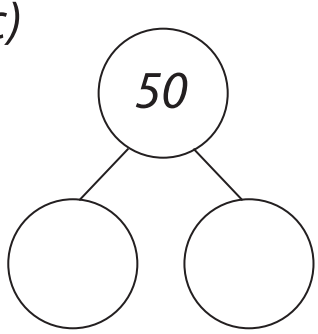

Choose any two numbers to make 50

4) Sam has 20 tokens in one hand and 15 in the other. How many tokens does Sam have altogether? _____

5) Sam needs 30 stamps. If Sam has 12, how many more stamps does Sam need? _____

6) Sam has 30 counters. He gives 18 counters to Kim. How many counters does Sam have left? _____

7) 15 add 15 is equal to 10 add _____

8) 10 add 20 is equal to 60 take away _____

COPYRIGHT STUDYLADDER