Push or Pull forces

Name: _____ Date: _____

Which force is being applied to each object? (push or pull)

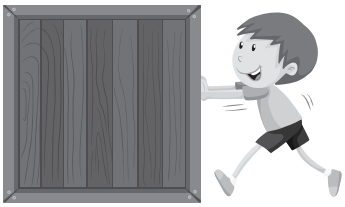

_____

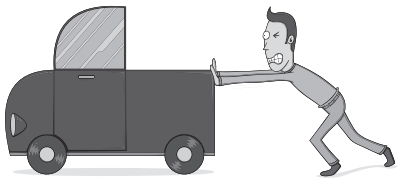

_____

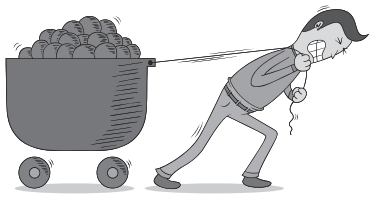

_____

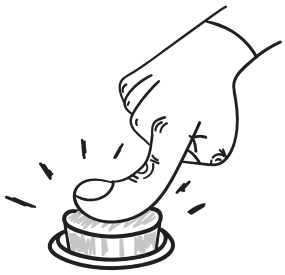

_____

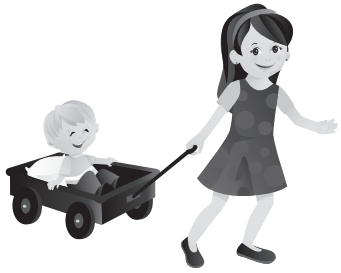

_____

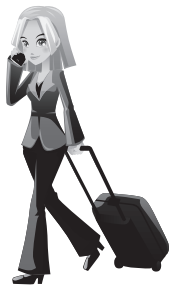

_____

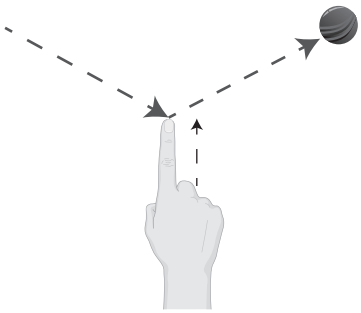

Which force made the marble change direction? (push or pull)

_____

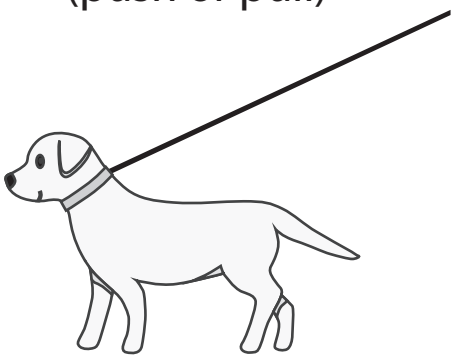

Which force stopped the dog from moving forward? (push or pull)

_____

Think of an example of an object being moved by a push force.

_____

_____

COPYRIGHT STUDYLADDER