Name: _____

The shapes are not drawn to scale.

1) Calculate the area of the square and rectangle.

a)

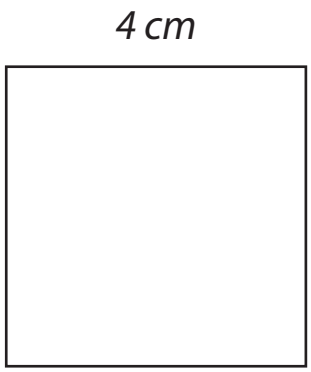

area =

b)

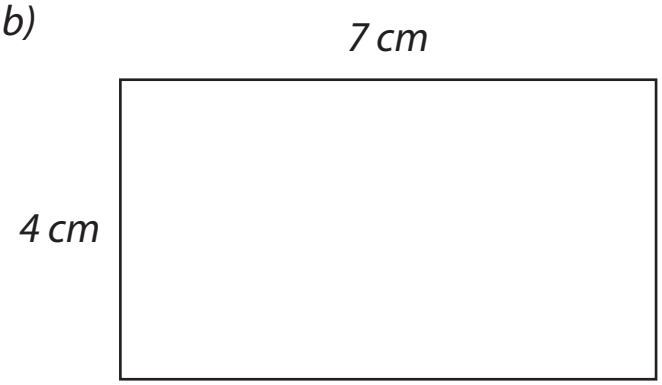

area =

2) What is the length of each side of a square with an area of 25 square centimeters?

_____

*3)

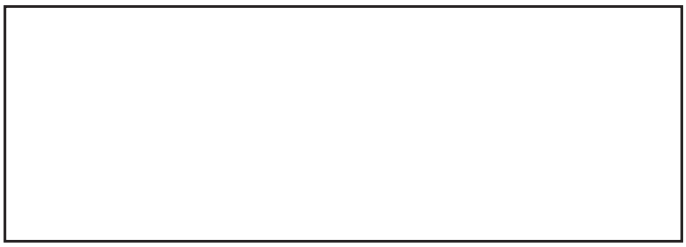

Label the lengths of each side of this rectangle with an area of 27 square centimeters.*

4) Draw and label the sides of two different rectangles, each with an area of 16 square centimeters.

COPYRIGHT STUDYLADDER

Name: _____

5) Jack wants to lay carpet in his bedroom.

a) How much carpet will Jack need if the room is 4 m long by 5 m wide? _____

b) The carpet that Jack wants to lay costs $50 per square meter.

What will be the total cost of the carpet? _____

6)

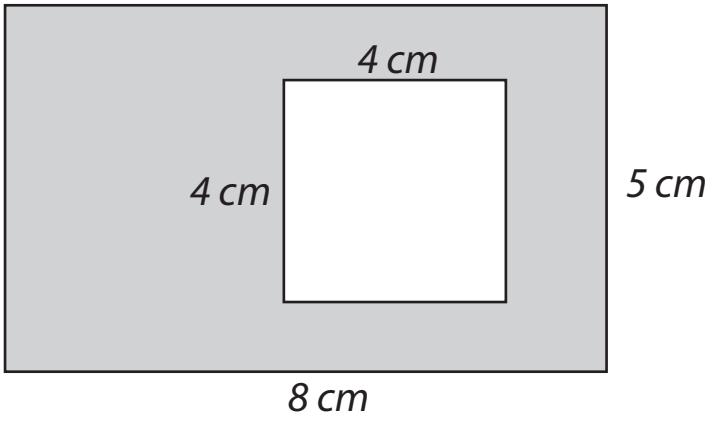

The length and width of both shapes are shown.

What is the area of the part shaded gray?

_____

7)

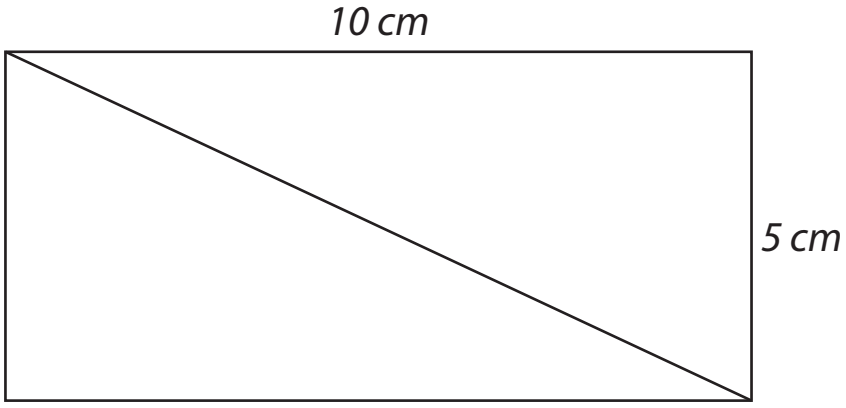

A line is drawn from each corner of this rectangle to create two triangles.

What is the area of each triangle? _____

8) Both a square and a rectangle have the same area.

The rectangle is 9 m long by 4 m wide.

What is the length of each side of the square? _____

COPYRIGHT STUDYLADDER