Name: _____

Multiplication and Division
- identifying amount in a group

Make the following groups:

A group of 5 stars

A group of 10 balls

A group of 8 CDs

How many in these groups?

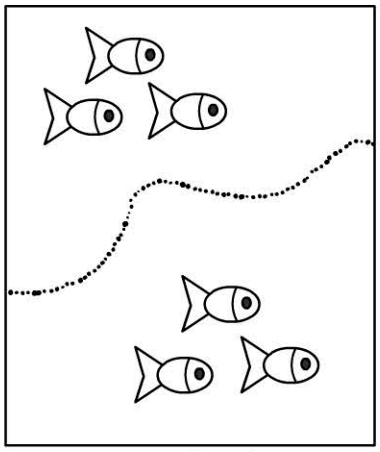

2 groups of ☐ fish

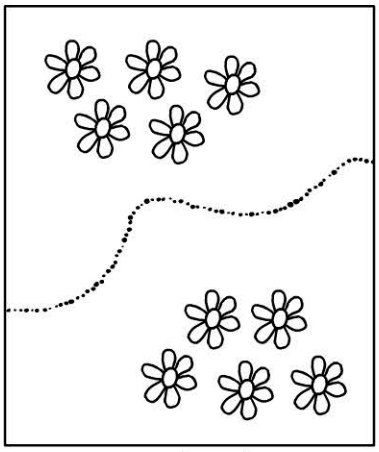

2 groups of ☐ flowers

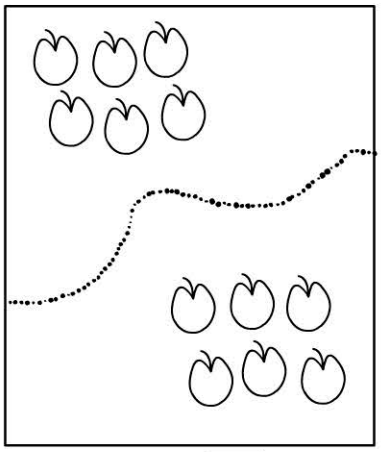

2 groups of ☐ apples

Draw the groups:

	3 groups of 2
	2 groups of 4
	1 group of 2

Copyright 2013 © Studyladder