Name: _____

You will need a ruler for this activity to draw straight lines.

1) Draw each shape.

Square

Rectangle

Triangle

Trapezoid

2)

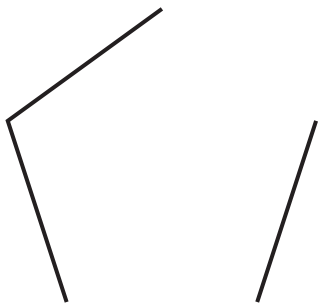

Sam started drawing a pentagon. Complete Sam's drawing.

COPYRIGHT STUDYLADDER

Name: _____

3)

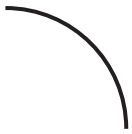

Sam started drawing some shapes. Which shapes is Sam drawing?

- ◯ square
- ◯ circle
- ◯ pentagon
- ◯ triangle

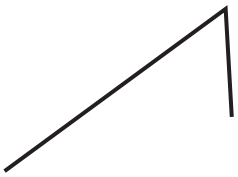

- ◯ square
- ◯ rectangle
- ◯ triangle
- ◯ circle

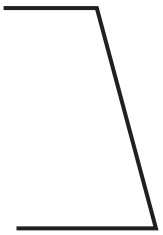

- ◯ square
- ◯ rectangle
- ◯ triangle
- ◯ trapezoid

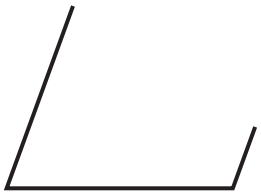

- ◯ rectangle
- ◯ parallelogram
- ◯ trapezoid
- ◯ square

4)

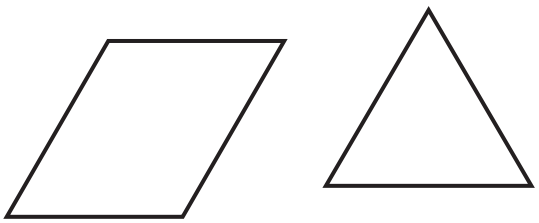

Sam has these two shapes.

Which shape could Sam make by joining them together?

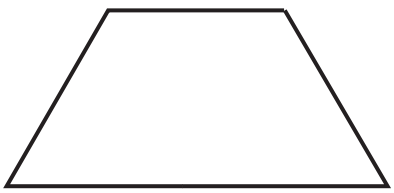

◯

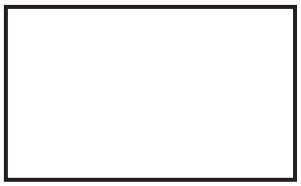

◯

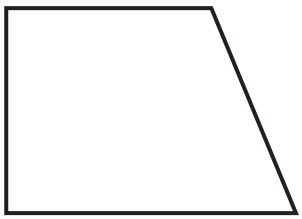

◯

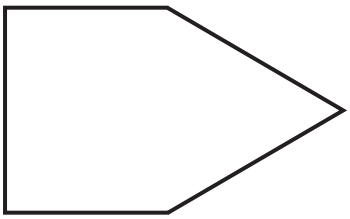

◯

COPYRIGHT STUDYLADDER

Name: _____

5) Which of these shapes has five sides?

- ◯ square
- ◯ rectangle
- ◯ triangle
- ◯ trapezoid

6)

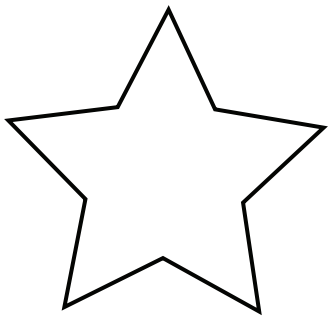

How many sides does the star have? _____

7)

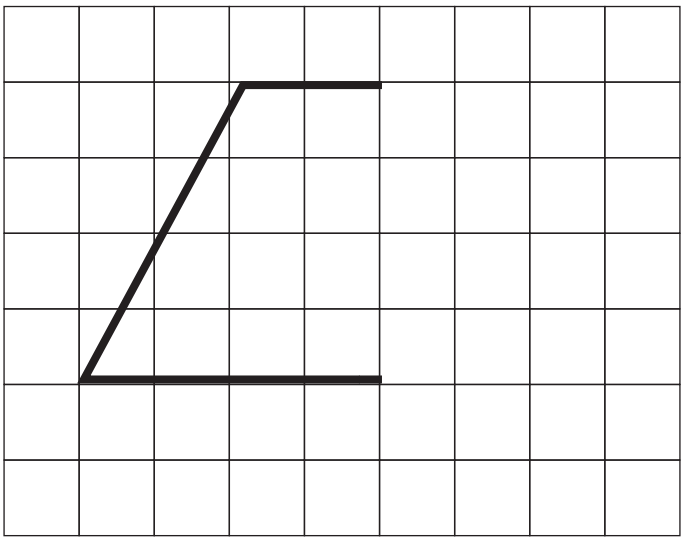

Sam drew half a trapezoid on a grid. Draw the other half?

8)

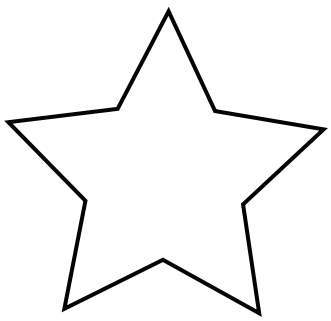

Draw a line through the star to create two identical shapes, each with six sides.

COPYRIGHT STUDYLADDER